A5

Frise numérique

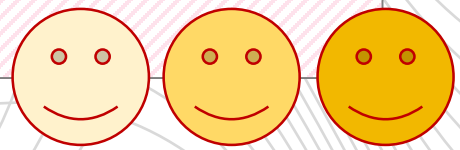

ou
File numérotée ?

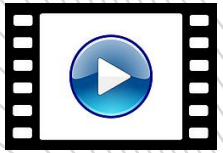

Ce que nous pouvons voir en classe

0	1	2	3	4	5	6	7	8	9	10

2 + 1 = 3

ou

2 – 1 = 1

Fayol Michel, *Quantifier*, Que sais-je ? 2012. p. 40-72

Exemple :

« Pierre gagne 4 billes et maintenant il en a 7 »

Ce problème peut être résolu par une addition à trou soit par une soustraction, mais pas par une addition.

Cf. Classification de G. Vergnaud (tout et parties)

Progressivité dans les apprentissages :

- les représentations (codes analogiques),
- la bande numérique,
- la file numérotée,
- et la règle graduée.

Cette thématique est à évoquer lors d’une réunion de cycle.

Les doigts de la main
Une collection intermédiaire
Quantités transportables

Les dés
Une constellation sociale

« Parler » le nombre, à l'aide des décompositions et des mots-nombres.

Les cartes à points

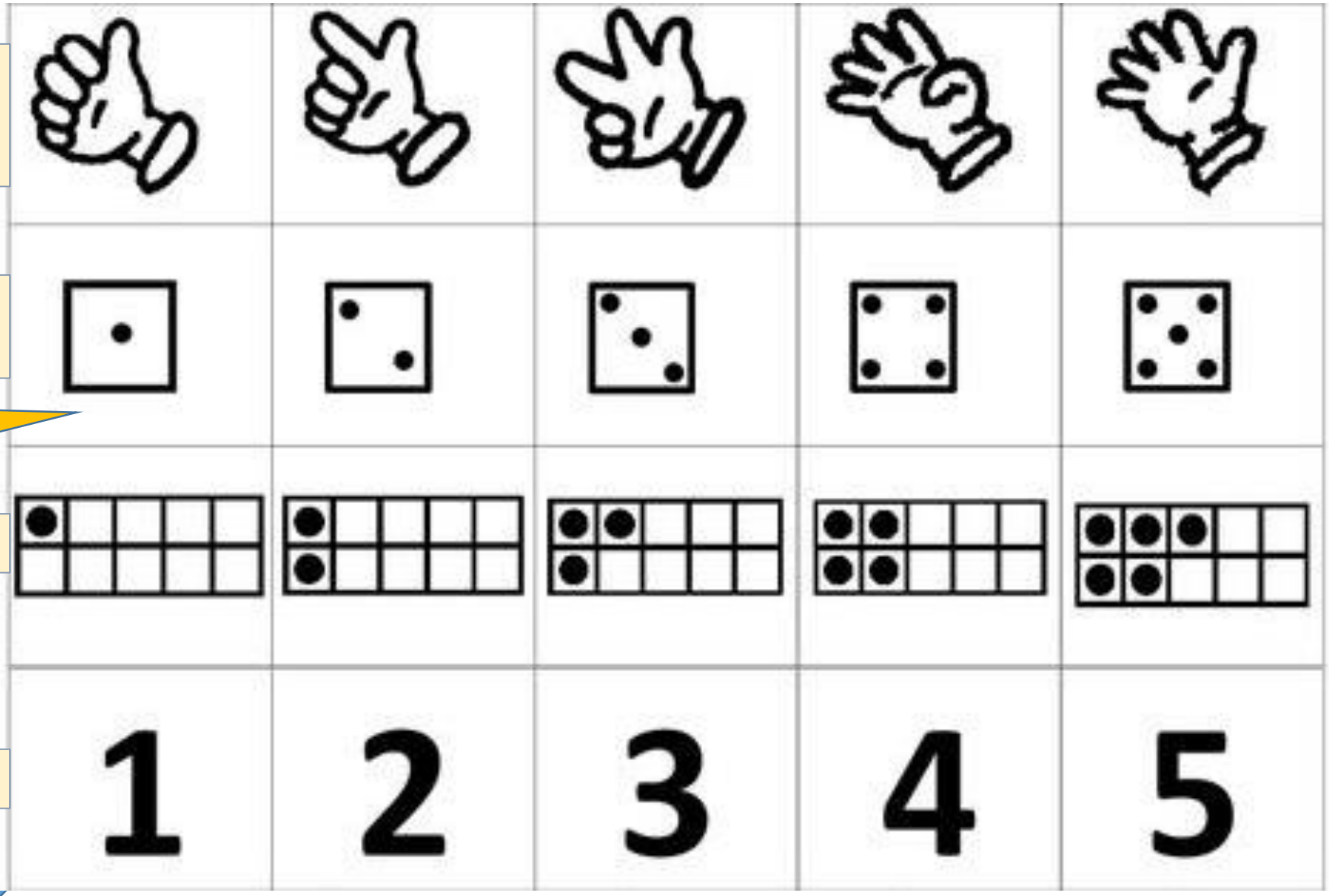

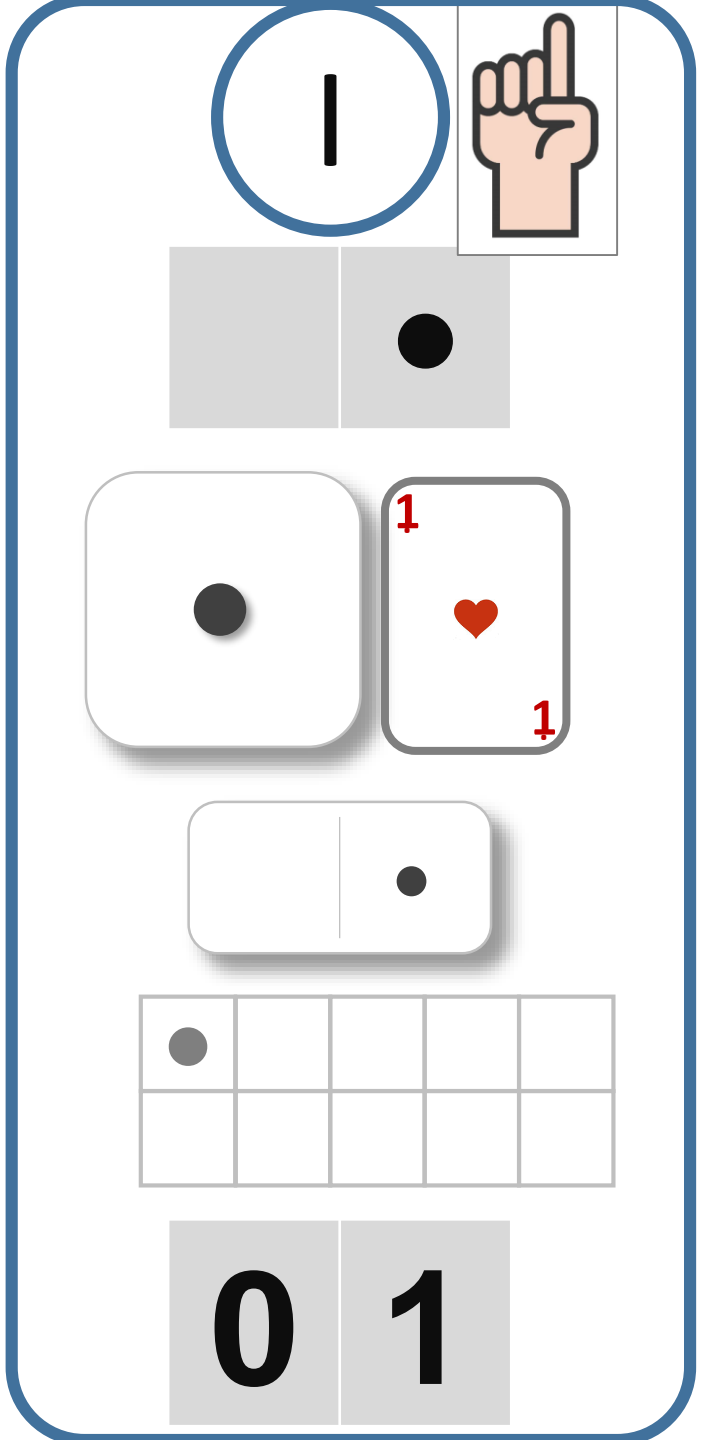

Les écritures chiffrées

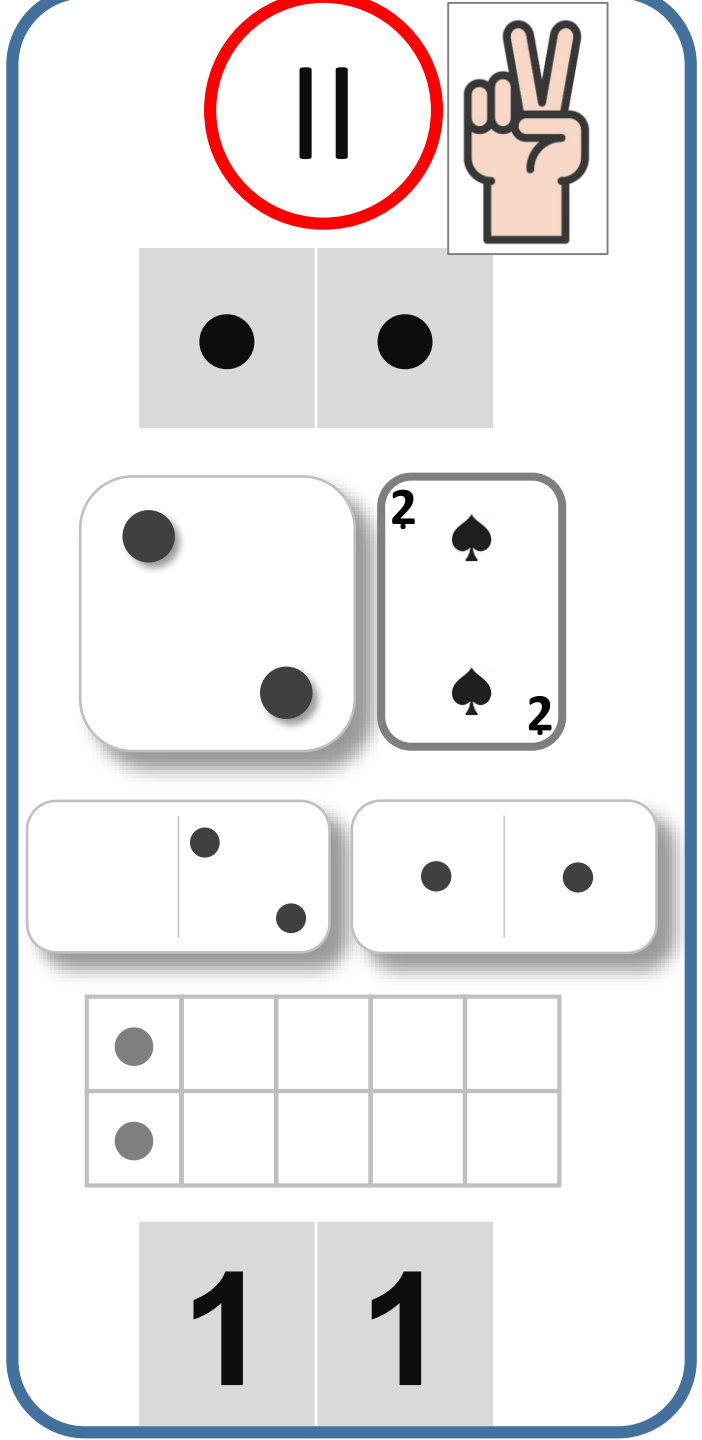

I
1
1
0 1

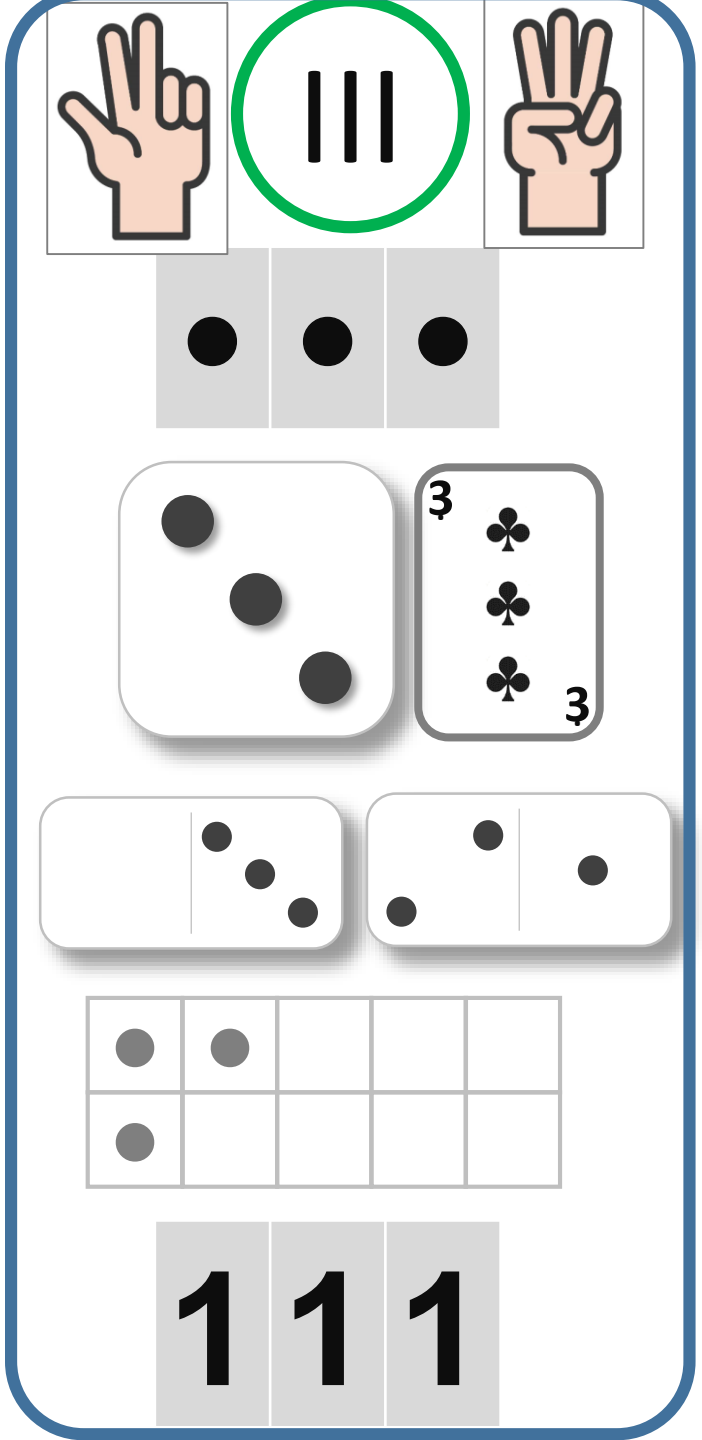

II
2
2
1 1

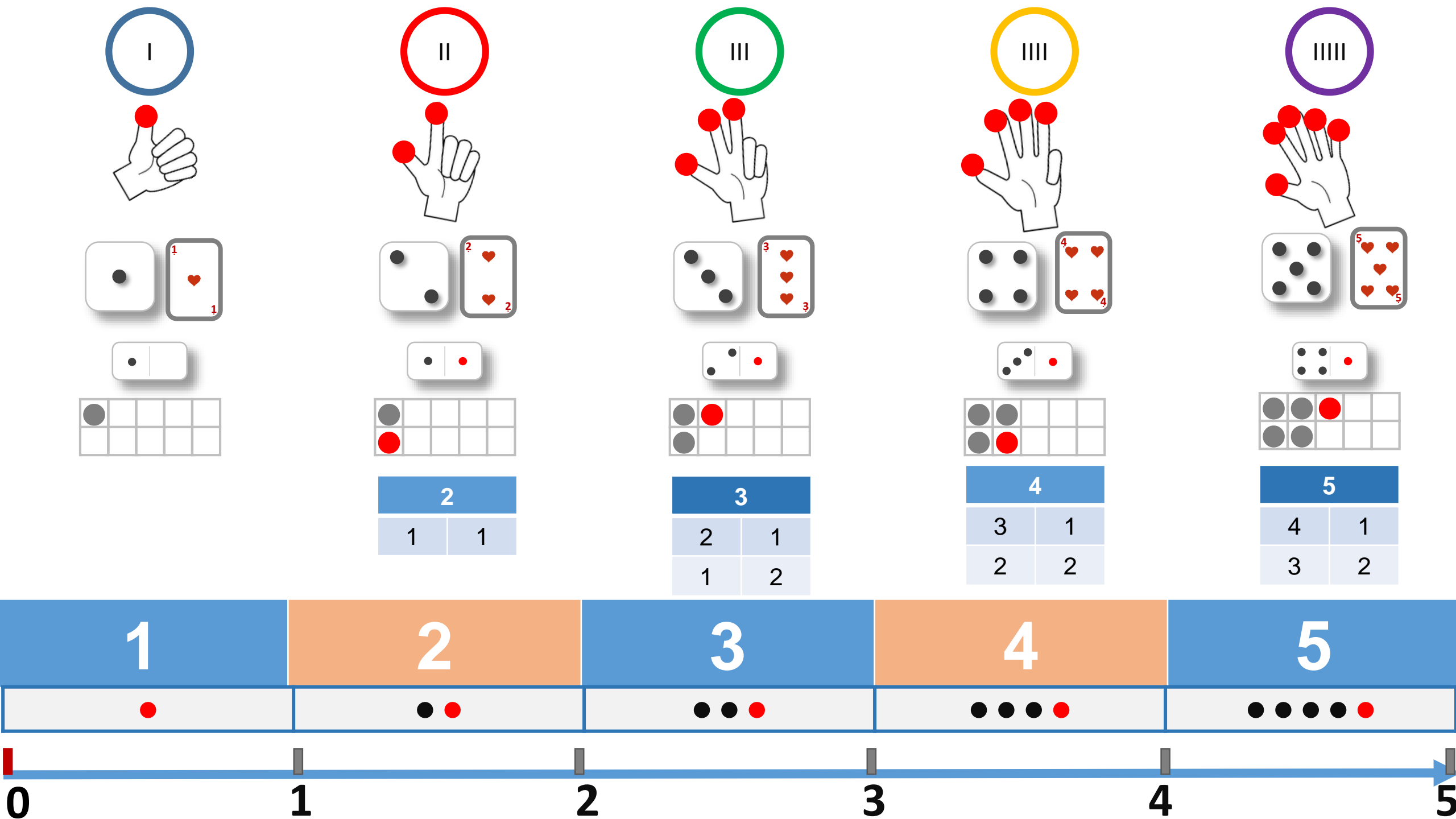

III
3
3
1 1 1

I
II
III
IIII
IIIII
2
1 1
3
2 1
1 2
4
3 1
2 2
5
4 1
3 2
1
2
3
4
5
0
1
2
3
4
5

LE NOMBRE DU JOUR

AVANT

Ecris le nombre

APRES

Dessine le nombre de jetons

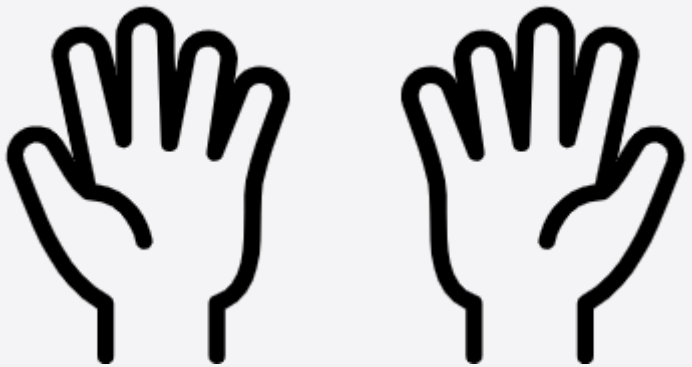

Colorie le nombre de doigts

Décompose le nombre

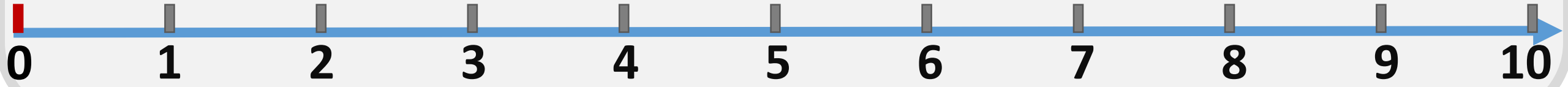

Place le nombre du jour sur la ligne graduée